Pirate Subtraction

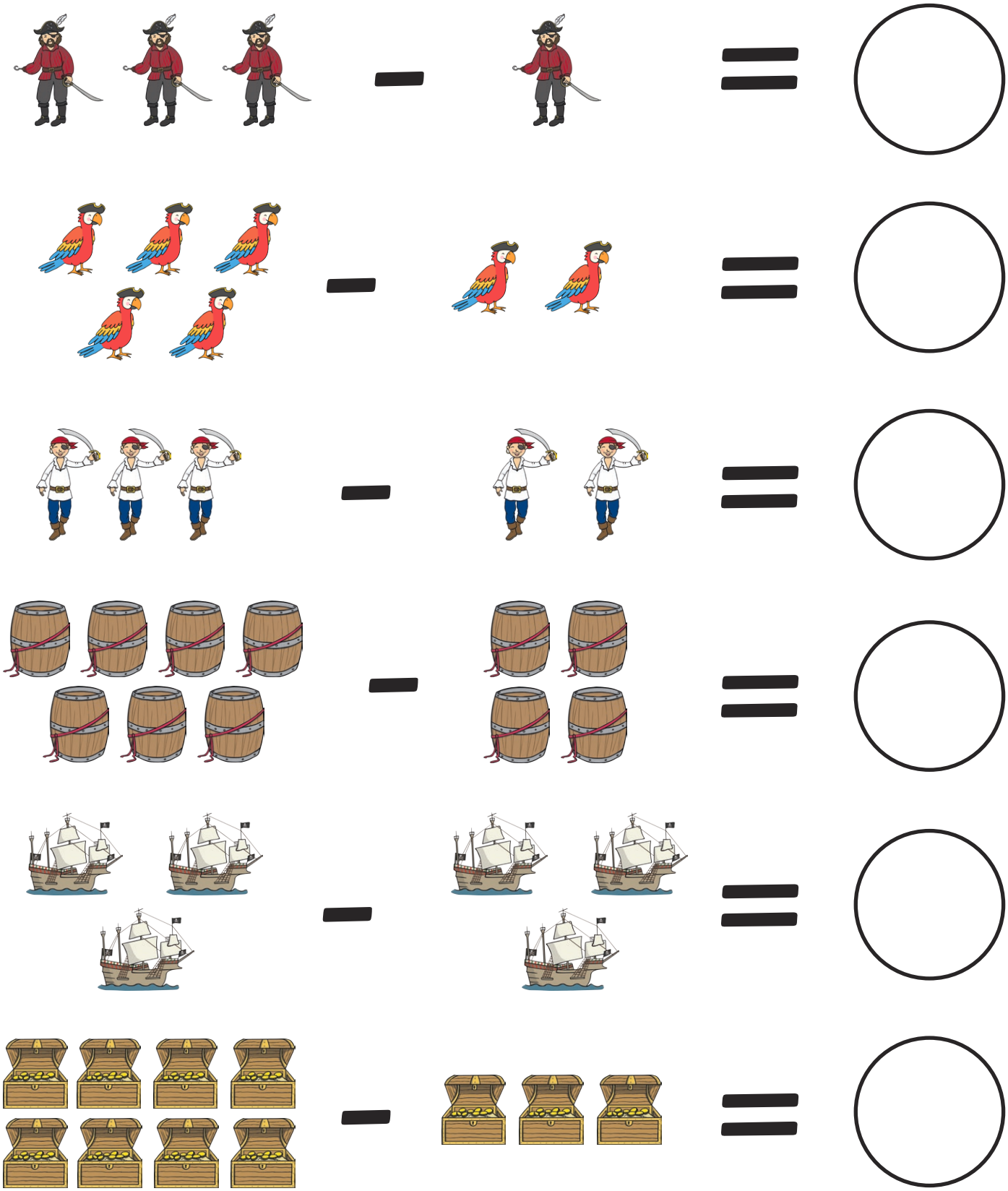

Write the answers in the circles.

visit twinkl.com

Pirate Subtraction **Answers**

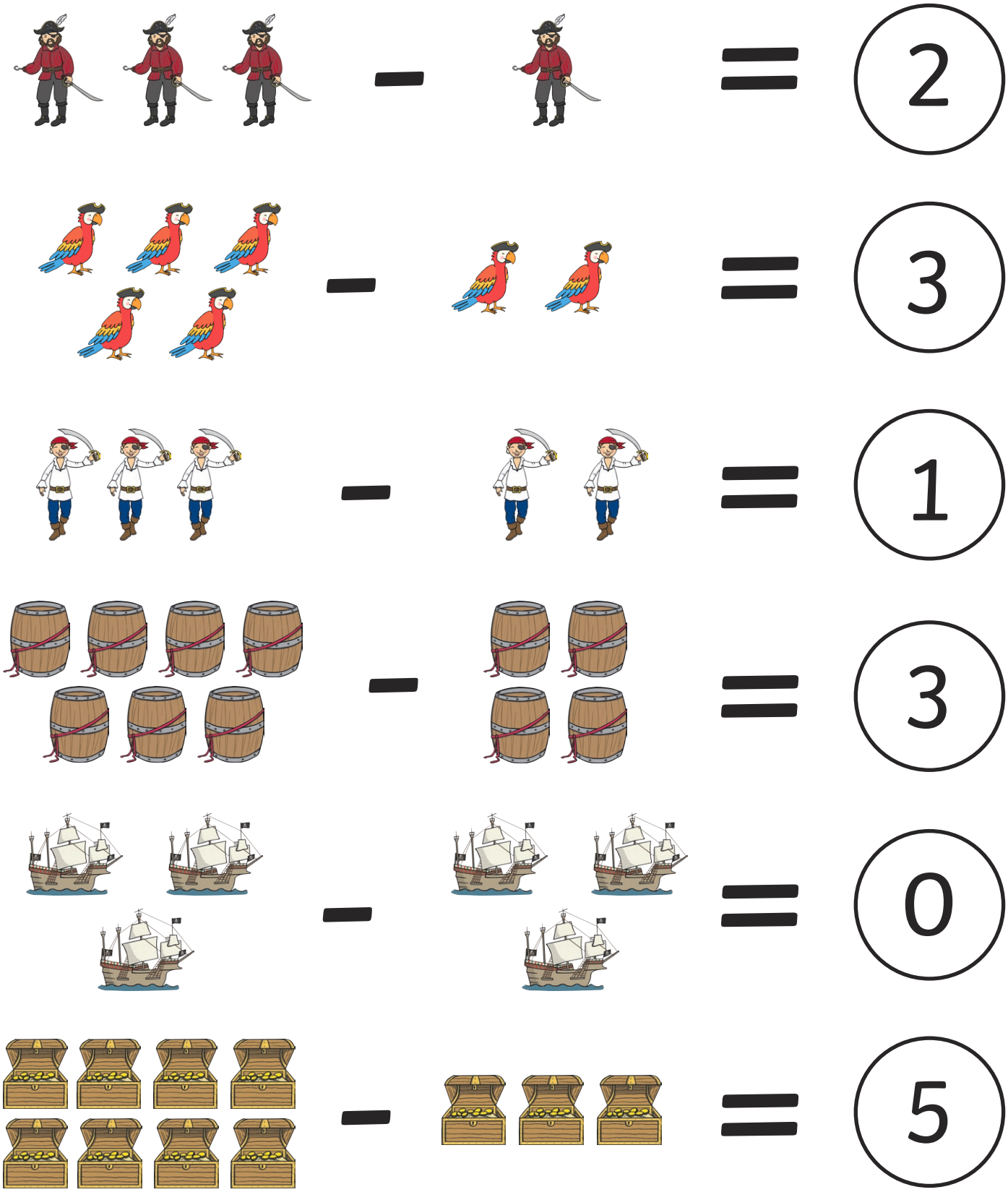

Write the answers in the circles.

visit twinkl.com