Smarties Fractions

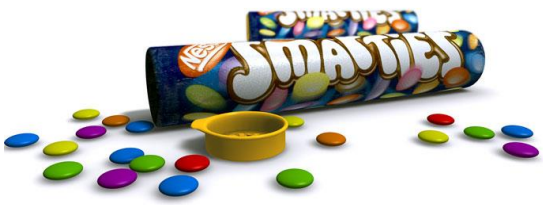

Count how many Smarties of each colour you have in the tube. Draw the correct number of Smarties in each circle to show this.

Red

Yellow

Blue

Purple

Pink

Orange

Green

Brown

How many do you have altogether?

Smarties Fractions

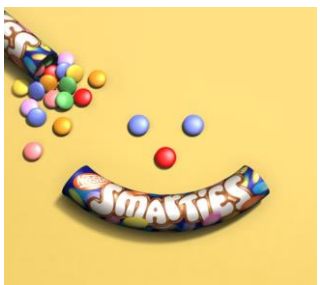

Fill in the table below with the number and fraction of each colour of Smarties in the tube.

Colour of Smartie	Number in tube	Fraction in box
Blue		
Brown		
Green		
Orange		
Pink		
Purple		
Red		
Yellow		